Back to School Subtraction up to 20

Write down the answers in the circles.

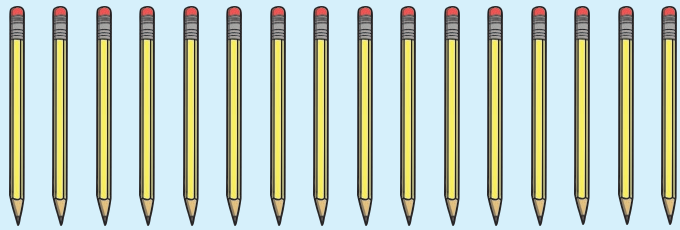

- 5 =

0 1 2 3 4 5 6 7 8 9 10 11 12 13 14 15 16 17 18 19 20

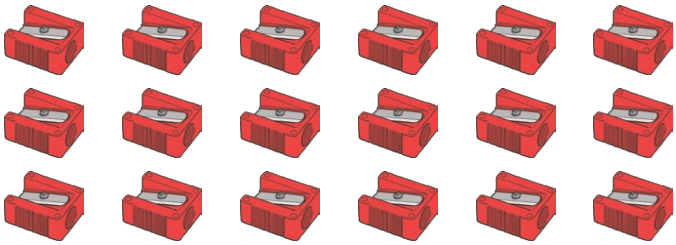

- 8 =

0 1 2 3 4 5 6 7 8 9 10 11 12 13 14 15 16 17 18 19 20

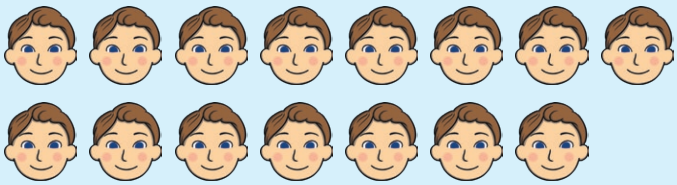

- 2 =

0 1 2 3 4 5 6 7 8 9 10 11 12 13 14 15 16 17 18 19 20

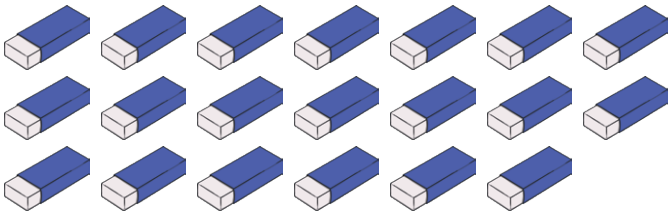

- 8 =

0 1 2 3 4 5 6 7 8 9 10 11 12 13 14 15 16 17 18 19 20

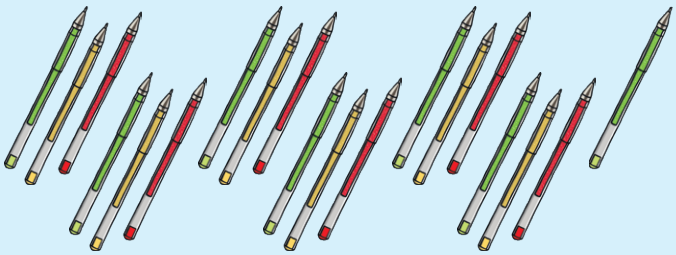

- 4 =

0 1 2 3 4 5 6 7 8 9 10 11 12 13 14 15 16 17 18 19 20

Back to School Subtraction up to 20

Answers

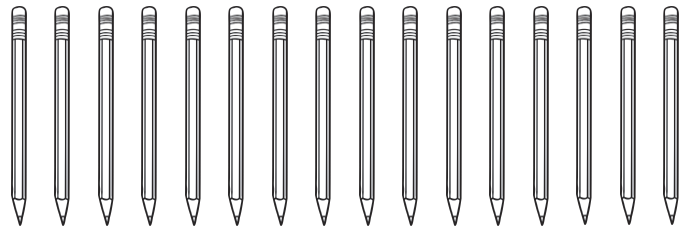

- 5 = 11

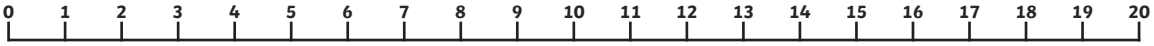

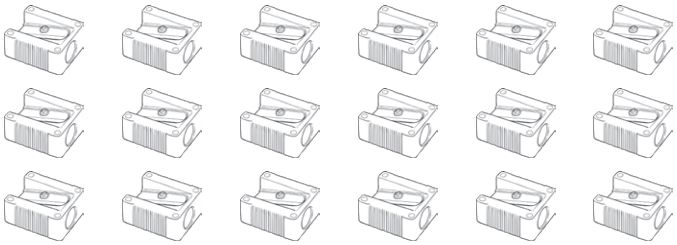

- 8 = 10

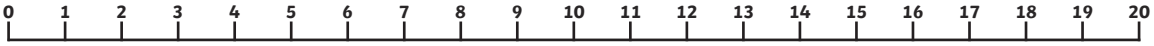

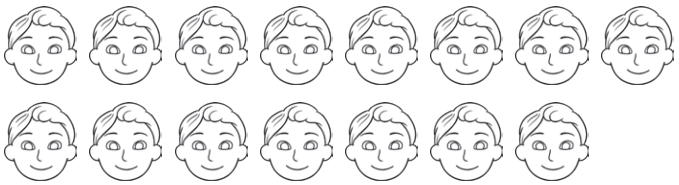

- 2 = 13

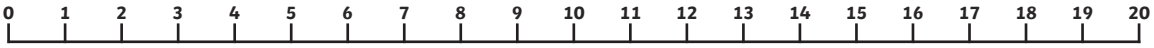

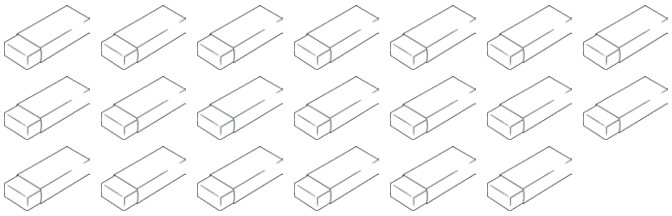

- 8 = 12

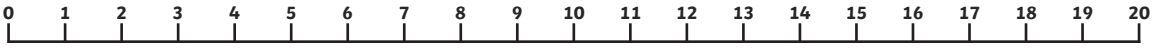

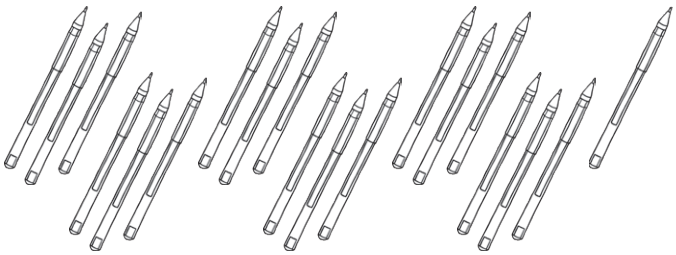

- 4 = 15

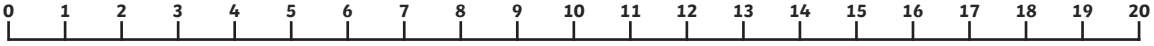

Back to School Subtraction up to 20

Write down the answers in the circles.

20 - 6 =

0 1 2 3 4 5 6 7 8 9 10 11 12 13 14 15 16 17 18 19 20

17 - 9 =

0 1 2 3 4 5 6 7 8 9 10 11 12 13 14 15 16 17 18 19 20

14 - 6 =

0 1 2 3 4 5 6 7 8 9 10 11 12 13 14 15 16 17 18 19 20

16 - 5 =

0 1 2 3 4 5 6 7 8 9 10 11 12 13 14 15 16 17 18 19 20

19 - 6 =

0 1 2 3 4 5 6 7 8 9 10 11 12 13 14 15 16 17 18 19 20

twinkl

visit twinkl.com

twinkl Quality Standard Approved

Back to School Subtraction up to 20

Answers

20 - 6 = 14

0 1 2 3 4 5 6 7 8 9 10 11 12 13 14 15 16 17 18 19 20

17 - 9 = 8

0 1 2 3 4 5 6 7 8 9 10 11 12 13 14 15 16 17 18 19 20

14 - 6 = 8

0 1 2 3 4 5 6 7 8 9 10 11 12 13 14 15 16 17 18 19 20

16 - 5 = 11

0 1 2 3 4 5 6 7 8 9 10 11 12 13 14 15 16 17 18 19 20

19 - 6 = 13

0 1 2 3 4 5 6 7 8 9 10 11 12 13 14 15 16 17 18 19 20

Back to School Subtraction up to 20

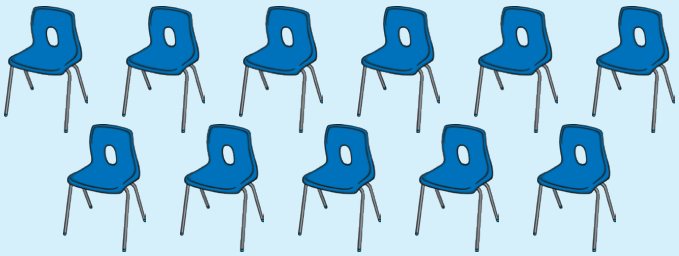

Write down the answers in the circles.

- ◯ = 3

0 1 2 3 4 5 6 7 8 9 10 11 12 13 14 15 16 17 18 19 20

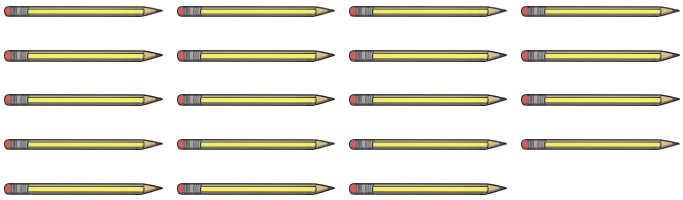

- 13 = ◯

0 1 2 3 4 5 6 7 8 9 10 11 12 13 14 15 16 17 18 19 20

18 - ◯ = 9

0 1 2 3 4 5 6 7 8 9 10 11 12 13 14 15 16 17 18 19 20

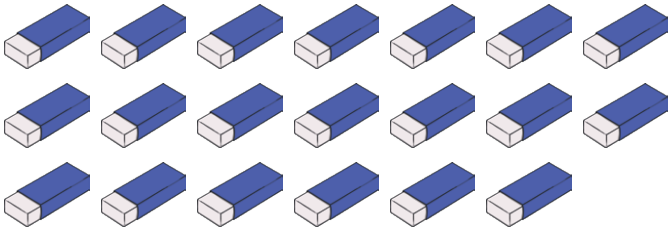

- 9 = ◯

0 1 2 3 4 5 6 7 8 9 10 11 12 13 14 15 16 17 18 19 20

◯ - 7 = 8

0 1 2 3 4 5 6 7 8 9 10 11 12 13 14 15 16 17 18 19 20

Back to School Subtraction up to 20

Answers

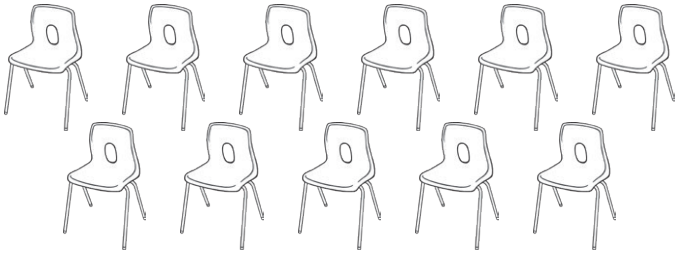

- 8 = 3

0 1 2 3 4 5 6 7 8 9 10 11 12 13 14 15 16 17 18 19 20

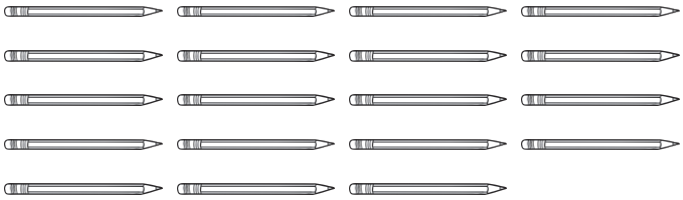

- 13 = 6

0 1 2 3 4 5 6 7 8 9 10 11 12 13 14 15 16 17 18 19 20

18 - 9 = 9

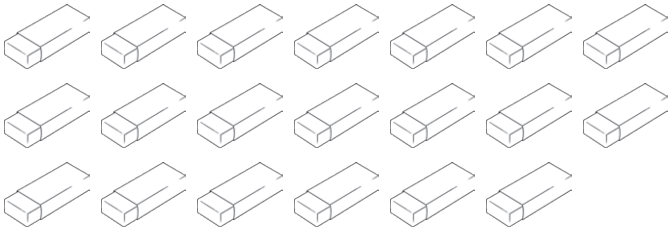

0 1 2 3 4 5 6 7 8 9 10 11 12 13 14 15 16 17 18 19 20

- 9 = 11

0 1 2 3 4 5 6 7 8 9 10 11 12 13 14 15 16 17 18 19 20

15 - 7 = 8

0 1 2 3 4 5 6 7 8 9 10 11 12 13 14 15 16 17 18 19 20